DNA Fingerprinting Analysis

Name _____
Date _____ **Per.** ___

How do Forensic Scientists test DNA?

In order to compare DNA from evidence to the DNA found in suspects, DNA fingerprints need to be created. This involves multiple steps.

Step 1) DNA is extracted from cells found on the scene or from the suspects.

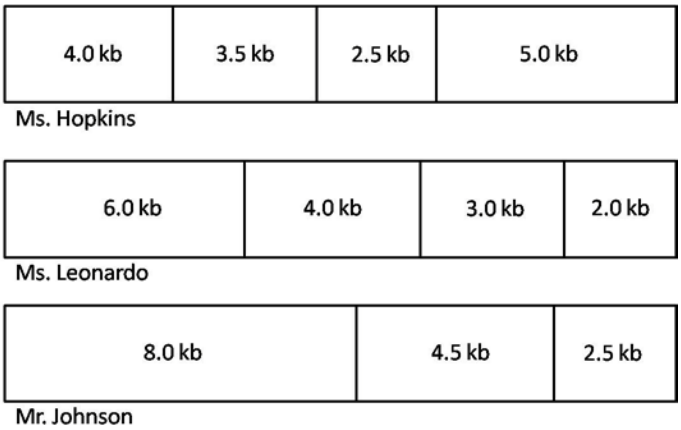

Below are three strips that represent DNA from Ms. Leonardo, Mr. Johnson, and Ms. Hopkins.

→Color each DNA strip a different color and label each suspect with their color.

☐ Ms. Hopkins ☐ Ms. Leonardo ☐ Mr. Johnson

Step 2) DNA is mixed with **restriction enzymes** which cut the DNA in predictable places. Because everyone's DNA is different the enzyme will cut each strand differently, making a unique pattern with the DNA fragments.

→Indicate the number and length of each suspect's DNA fragments.

Ms. Hopkins 1. _____ 2. _____
3. _____ 4. _____

Ms. Leonardo 1. _____ 2. _____
3. _____ 4. _____

Mr. Johnson 1. _____ 2. _____
3. _____

Step 3) The DNA is put into a gel and electricity is added. This process is known as gel electrophoresis. Because DNA has a negative charge it wants to move towards the positive charge and so it moves down the gel. The smaller pieces are faster and therefore go farther. Thus, the fragments separate out on the gel according to their lengths, creating a unique fingerprint.

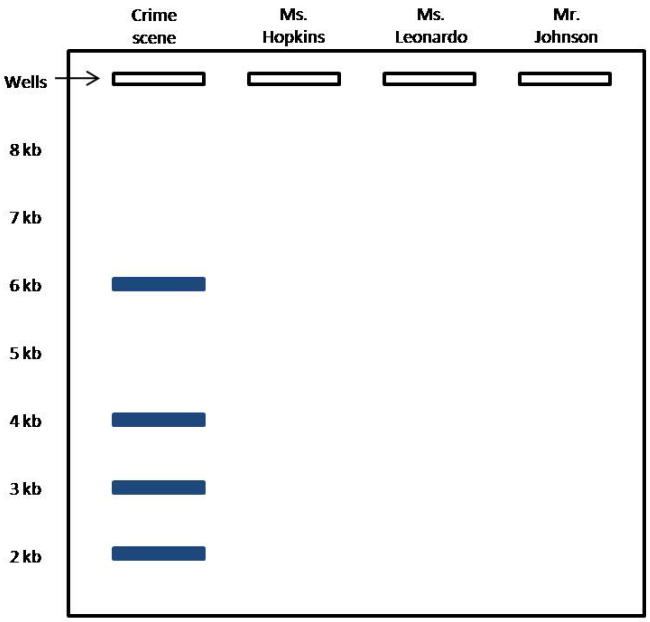

→Look at the sample gel provided. For each suspect draw and color in their fragments of DNA in the correct place in the gel. Be sure to keep each DNA band the same width as the well.

List the lengths of the crime scene DNA fragments.

_____

Step 4) The final step is to analyze the DNA fingerprints of the suspects and compare them to the evidence.

Who is the likely suspect? _____

1.

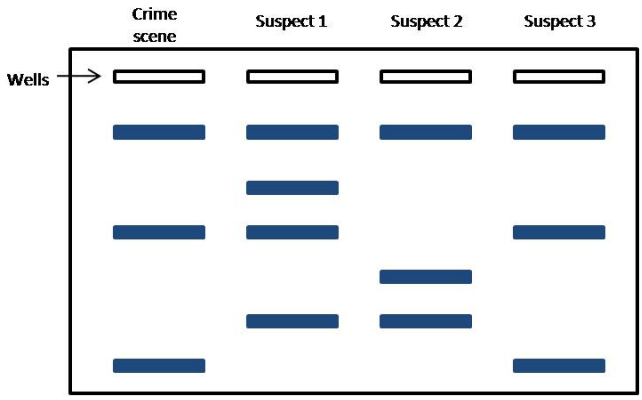

In a criminal case, the person can only be a match if

   _____

   _____

2.

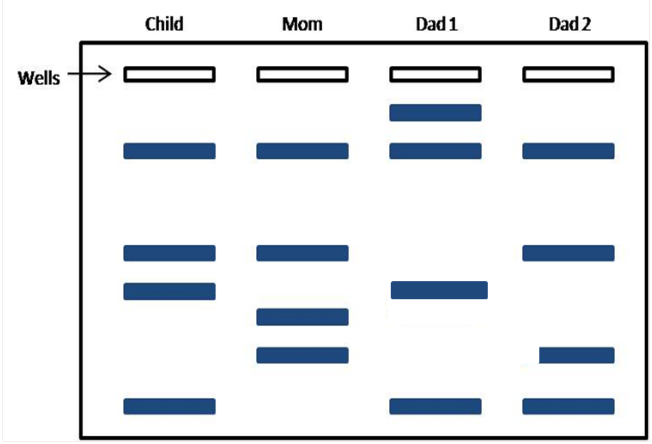

Examine the gel to the right. Which suspect's DNA was at the crime scene? _____
   How do you know?

   _____

   _____

3. In a paternity case, you need to compare the possible dad's DNA to the _____ and the _____. _____ of the kids bands should be the same as mom and _____ should be the same as dad.
4. Examine the gel to the right. Who is the child's father?

   _____

5. How do you know?

   _____

   _____

Gel Electrophoresis

6. Gel electrophoresis is a technique used to create _____ .
7. DNA fingerprints are used to compare people's DNA in the field of _____ to help solve crimes.

How Gel Electrophoresis works:

8. The DNA is cut into pieces by a _____ .
9. The DNA is loaded into _____ at one end of the _____ .
10. An electric current is applied to the gel, and the _____ charged DNA moves toward the _____ side of the gel.
11. Smaller fragments of DNA move _____ because it is easier for them to move through the gel matrix.
12. When the _____ fragments of DNA start to reach the end of the gel, the electricity is turned off.

    The gel is stained, so that the DNA can be seen and analyzed.

13. The _____ fragments of DNA are _____ from the wells and the _____ fragments of DNA are _____ to the wells.